NAME _____ DATE _____

# ATTRIBUTES OF GEOMETRY SHAPES

**Identify, build, and analyze two dimensional shapes with specified attributes.**

1)

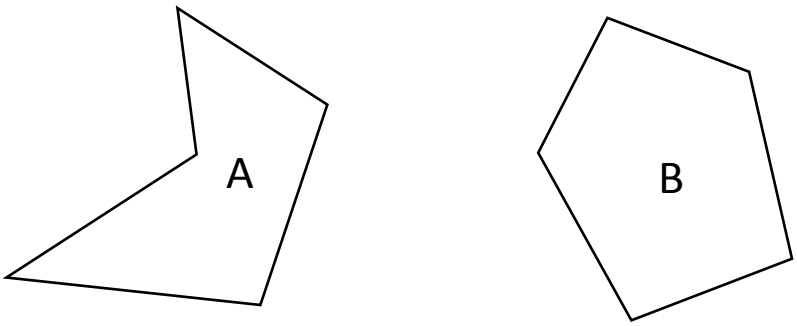

Explain why both polygon A and B are pentagons.

**Explanation:**

_____

2)

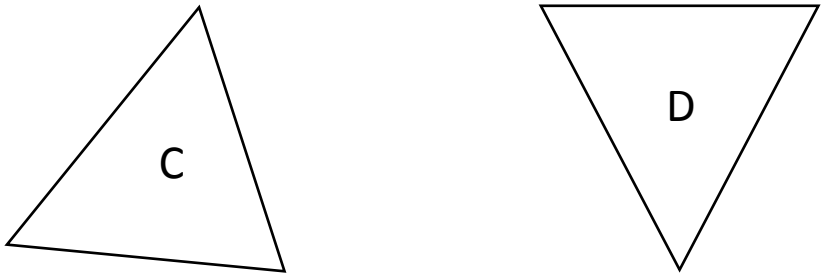

Explain why both polygon C and D are triangles.

**Explanation:**

_____

3)

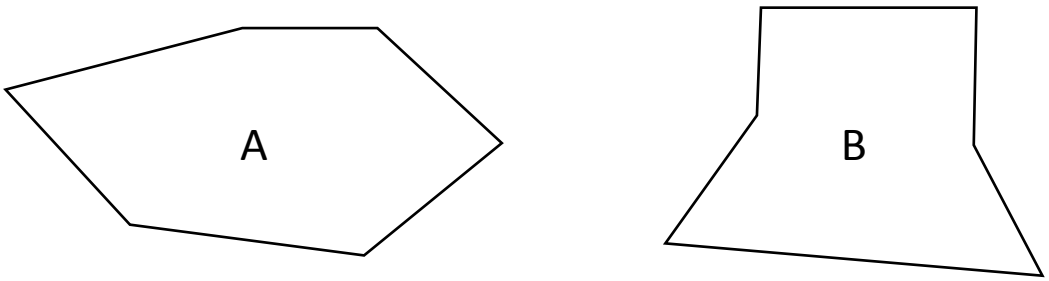

Explain why both polygon A and B are hexagons.

**Explanation:**

Because both polygons A and B have six sides and six angles each.

edubuzzkids.com © 2015. All Rights Reserved.